MAA AMC

American Mathematics Competitions

MAA American Mathematics Competitions

24th Annual

# AMC 10 A

Thursday, November 10, 2022

## INSTRUCTIONS

1. DO NOT TURN TO THE NEXT PAGE UNTIL YOUR COMPETITION MANAGER TELLS YOU TO BEGIN.
2. This is a 25-question multiple-choice competition. For each question, only one answer choice is correct.
3. Mark your answer to each problem on the answer sheet with a #2 pencil. Check blackened answers for accuracy and erase errors completely. Only answers that are properly marked on the answer sheet will be scored.
4. SCORING: You will receive 6 points for each correct answer, 1.5 points for each problem left unanswered, and 0 points for each incorrect answer.
5. Only blank scratch paper, blank graph paper, rulers, compasses, and erasers are allowed as aids. No calculators, smartwatches, phones, or computing devices are allowed. No problems on the competition will require the use of a calculator.
6. Figures are not necessarily drawn to scale.
7. Before beginning the competition, your competition manager will ask you to record your name on the answer sheet.
8. You will have 75 minutes to complete the competition once your competition manager tells you to begin.
9. When you finish the competition, sign your name in the space provided on the answer sheet and complete the demographic information questions on the back of the answer sheet.

---

The problems and solutions for this AMC 10 A were prepared
by the MAA AMC 10/12 Editorial Board under the direction of
Gary Gordon and Carl Yerger, co-Editors-in-Chief.

The MAA AMC office reserves the right to disqualify scores from a school if it determines that the rules or the required security procedures were not followed.

The publication, reproduction, or communication of the problems or solutions of this competition during the period when students are eligible to participate seriously jeopardizes the integrity of the results. Dissemination via phone, email, or digital media of any type during this period is a violation of the competition rules.

*Students who score well on this AMC 10 will be invited to take the 41st annual American Invitational Mathematics Examination (AIME) on Wednesday, March 8, 2023, or Thursday, March 16, 2023. More details about the AIME can be found at maa.org/AIME.*

© 2022 Mathematical Association of America

1. What is the value of
$$3+\cfrac{1}{3+\cfrac{1}{3+\frac{1}{3}}}\,?$$

**(A)** $\frac{31}{10}$ **(B)** $\frac{49}{15}$ **(C)** $\frac{33}{10}$ **(D)** $\frac{109}{33}$ **(E)** $\frac{15}{4}$

2. Mike cycled 15 laps in 57 minutes. Assume he cycled at a constant speed throughout. Approximately how many laps did he complete in the first 27 minutes?

**(A)** 5 **(B)** 7 **(C)** 9 **(D)** 11 **(E)** 13

3. The sum of three numbers is 96. The first number is 6 times the third number, and the third number is 40 less than the second number. What is the absolute value of the difference between the first and second numbers?

**(A)** 1 **(B)** 2 **(C)** 3 **(D)** 4 **(E)** 5

4. In some countries, automobile fuel efficiency is measured in liters per 100 kilometers while other countries use miles per gallon. Suppose that 1 kilometer equals $m$ miles, and 1 gallon equals $\ell$ liters. Which of the following gives the fuel efficiency in liters per 100 kilometers for a car that gets $x$ miles per gallon?

**(A)** $\frac{x}{100\ell m}$ **(B)** $\frac{x\ell m}{100}$ **(C)** $\frac{\ell m}{100x}$ **(D)** $\frac{100}{x\ell m}$ **(E)** $\frac{100\ell m}{x}$

5. Square $ABCD$ has side length 1. Points $P$, $Q$, $R$, and $S$ each lie on a side of $ABCD$ so that $APQCRS$ is an equilateral convex hexagon with side length $s$. What is $s$ ?

**(A)** $\frac{\sqrt{2}}{3}$ **(B)** $\frac{1}{2}$ **(C)** $2-\sqrt{2}$ **(D)** $1-\frac{\sqrt{2}}{4}$ **(E)** $\frac{2}{3}$

6. Which expression is equal to $\left|a-2-\sqrt{(a-1)^2}\right|$ for $a<0$ ?

**(A)** $3-2a$ **(B)** $1-a$ **(C)** 1 **(D)** $a+1$ **(E)** 3

7. The least common multiple of a positive integer $n$ and 18 is 180, and the greatest common divisor of $n$ and 45 is 15. What is the sum of the digits of $n$ ?

**(A)** 3 **(B)** 6 **(C)** 8 **(D)** 9 **(E)** 12

8. A data set consists of 6 (not distinct) positive integers: 1, 7, 5, 2, 5, and $X$. The average (arithmetic mean) of the 6 numbers equals a value in the data set. What is the sum of all possible values of $X$?

**(A)** 10 **(B)** 26 **(C)** 32 **(D)** 36 **(E)** 40

9.

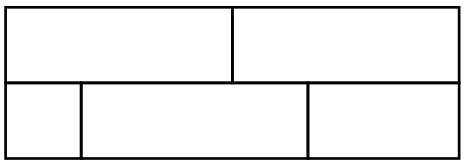

A rectangle is partitioned into 5 regions as shown. Each region is to be painted a solid color—red, orange, yellow, blue, or green—so that regions that touch are painted different colors, and colors can be used more than once. How many different colorings are possible?

**(A)** 120 **(B)** 270 **(C)** 360 **(D)** 540 **(E)** 720

10.

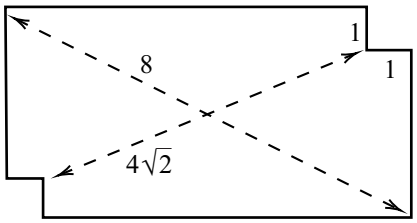

Daniel finds a rectangular index card and measures its diagonal to be 8 centimeters. Daniel then cuts out equal squares of side 1 cm at two opposite corners of the index card and measures the distance between the two closest vertices of these squares to be $4\sqrt{2}$ centimeters, as shown below. What is the area of the original index card?

**(A)** 14 **(B)** $10\sqrt{2}$ **(C)** 16 **(D)** $12\sqrt{2}$ **(E)** 18

11. Ted mistakenly wrote $2^m \cdot \sqrt{\frac{1}{4096}}$ as $2 \cdot \sqrt[m]{\frac{1}{4096}}$. What is the sum of all real numbers $m$ for which these two expressions have the same value?

**(A)** 5 **(B)** 6 **(C)** 7 **(D)** 8 **(E)** 9

12. On Halloween 31 children walked into the principal's office asking for candy. They can be classified into three types: Some always lie; some always tell the truth; and some alternately lie and tell the truth. The alternaters arbitrarily choose their first response, either a lie or the truth, but each subsequent statement has the opposite truth value from its predecessor. The principal asked everyone the same three questions in this order.

"Are you a truth-teller?" The principal gave a piece of candy to each of the 22 children who answered yes.

"Are you an alternater?" The principal gave a piece of candy to each of the 15 children who answered yes.

"Are you a liar?" The principal gave a piece of candy to each of the 9 children who answered yes.

How many pieces of candy in all did the principal give to the children who always tell the truth?

**(A)** 7 **(B)** 12 **(C)** 21 **(D)** 27 **(E)** 31

13. Let $\triangle ABC$ be a scalene triangle. Point $P$ lies on $\overline{BC}$ so that $\overline{AP}$ bisects $\angle BAC$. The line through $B$ perpendicular to $\overline{AP}$ intersects the line through $A$ parallel to $\overline{BC}$ at point $D$. Suppose $BP = 2$ and $PC = 3$. What is $AD$ ?

**(A)** 8 **(B)** 9 **(C)** 10 **(D)** 11 **(E)** 12

14. How many ways are there to split the integers 1 through 14 into 7 pairs so that in each pair the greater number is at least 2 times the lesser number?

**(A)** 108 **(B)** 120 **(C)** 126 **(D)** 132 **(E)** 144

15. Quadrilateral $ABCD$ with side lengths $AB = 7$, $BC = 24$, $CD = 20$, and $DA = 15$ is inscribed in a circle. The area interior to the circle but exterior to the quadrilateral can be written in the form $\frac{a\pi - b}{c}$, where $a$, $b$, and $c$ are positive integers such that $a$ and $c$ have no common prime factor. What is $a + b + c$ ?

**(A)** 260 **(B)** 855 **(C)** 1235 **(D)** 1565 **(E)** 1997

16. The roots of the polynomial $10x^3 - 39x^2 + 29x - 6$ are the height, length, and width of a rectangular box (right rectangular prism). A new rectangular box is formed by lengthening each edge of the original box by 2 units. What is the volume of the new box?

**(A)** $\frac{24}{5}$ **(B)** $\frac{42}{5}$ **(C)** $\frac{81}{5}$ **(D)** 30 **(E)** 48

17. How many three-digit positive integers $\underline{a}\,\underline{b}\,\underline{c}$ are there whose nonzero digits $a$, $b$, and $c$ satisfy

$$0.\overline{\underline{a}\,\underline{b}\,\underline{c}} = \frac{1}{3}(0.\overline{a} + 0.\overline{b} + 0.\overline{c})\,?$$

(The bar indicates digit repetition; thus $0.\overline{\underline{a}\,\underline{b}\,\underline{c}}$ is the infinite repeating decimal $0.\underline{a}\,\underline{b}\,\underline{c}\,\underline{a}\,\underline{b}\,\underline{c}\,\ldots$.)

**(A)** 9 **(B)** 10 **(C)** 11 **(D)** 13 **(E)** 14

18. Let $T_k$ be the transformation of the coordinate plane that first rotates the plane $k$ degrees counterclockwise around the origin and then reflects the plane across the $y$-axis. What is the least positive integer $n$ such that performing the sequence of transformations $T_1, T_2, T_3, \ldots, T_n$ returns the point $(1, 0)$ back to itself?

**(A)** 359 **(B)** 360 **(C)** 719 **(D)** 720 **(E)** 721

19. Let $L_n$ denote the least common multiple of the numbers $1, 2, 3, \ldots, n$, and let $h$ be the unique positive integer such that

$$\frac{1}{1} + \frac{1}{2} + \frac{1}{3} + \cdots + \frac{1}{17} = \frac{h}{L_{17}}.$$

What is the remainder when $h$ is divided by 17 ?

**(A)** 1 **(B)** 3 **(C)** 5 **(D)** 7 **(E)** 9

20. A four-term sequence is formed by adding each term of a four-term arithmetic sequence of positive integers to the corresponding term of a four-term geometric sequence of positive integers. The first three terms of the resulting four-term sequence are 57, 60, and 91. What is the fourth term of this sequence?

**(A)** 190 **(B)** 194 **(C)** 198 **(D)** 202 **(E)** 206

21.

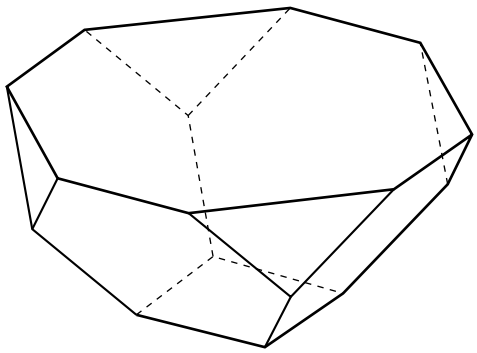

A bowl is formed by attaching four regular hexagons of side 1 to a square of side 1. The edges of adjacent hexagons coincide, as shown in the figure. What is the area of the octagon obtained by joining the top eight vertices of the four hexagons, situated on the rim of the bowl?

**(A)** 6 **(B)** 7 **(C)** $5 + 2\sqrt{2}$ **(D)** 8 **(E)** 9

22. Suppose that 13 cards numbered $1, 2, 3, \ldots, 13$ are arranged in a row. The task is to pick them up in numerically increasing order, working repeatedly from left to right. In the example below, cards 1, 2, 3 are picked up on the first pass, 4 and 5 on the second pass, 6 on the third pass, 7, 8, 9, 10 on the fourth pass, and 11, 12, 13 on the fifth pass.

| | | | | | | | | | | | | |
|---|---|---|---|---|---|---|---|---|---|---|---|---|
| 7 | 11 | 8 | 6 | 4 | 5 | 9 | 12 | 1 | 13 | 10 | 2 | 3 |

For how many of the 13! possible orderings of the cards will the 13 cards be picked up in exactly two passes?

**(A)** 4082 **(B)** 4095 **(C)** 4096 **(D)** 8178 **(E)** 8191

23. Isosceles trapezoid $ABCD$ has parallel sides $\overline{AD}$ and $\overline{BC}$, with $BC < AD$ and $AB = CD$. There is a point $P$ in the plane such that $PA = 1$, $PB = 2$, $PC = 3$, and $PD = 4$. What is $\frac{BC}{AD}$ ?

**(A)** $\frac{1}{4}$ **(B)** $\frac{1}{3}$ **(C)** $\frac{1}{2}$ **(D)** $\frac{2}{3}$ **(E)** $\frac{3}{4}$

24. How many strings of length 5 formed from the digits $0, 1, 2, 3, 4$ are there such that for each $j \in \{1, 2, 3, 4\}$, at least $j$ of the digits are less than $j$ ? (For example, 02214 satisfies this condition because it contains at least 1 digit less than 1, at least 2 digits less than 2, at least 3 digits less than 3, and at least 4 digits less than 4. The string 23404 does not satisfy the condition because it does not contain at least 2 digits less than 2.)

**(A)** 500 **(B)** 625 **(C)** 1089 **(D)** 1199 **(E)** 1296

25.

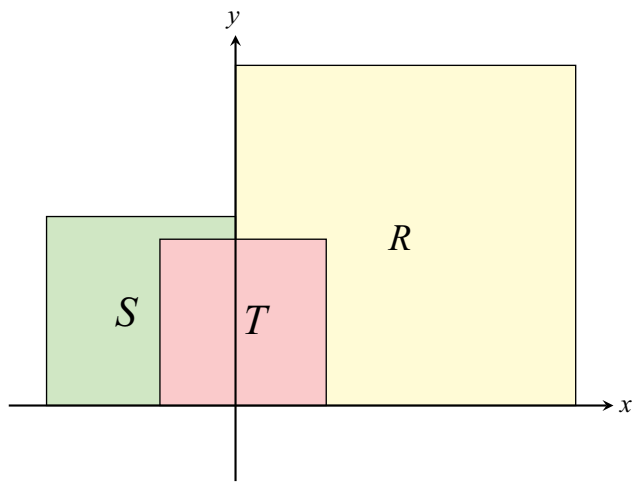

Let $R$, $S$, and $T$ be squares that have vertices at lattice points (i.e., points whose coordinates are both integers) in the coordinate plane, together with their interiors. The bottom edge of each square is on the $x$-axis. The left edge of $R$ and the right edge of $S$ are on the $y$-axis, and $R$ contains $\frac{9}{4}$ as many lattice points as does $S$. The top two vertices of $T$ are in $R \cup S$, and $T$ contains $\frac{1}{4}$ of the lattice points contained in $R \cup S$. See the figure (not drawn to scale).

The fraction of lattice points in $S$ that are in $S \cap T$ is 27 times the fraction of lattice points in $R$ that are in $R \cap T$. What is the minimum possible value of the edge length of $R$ plus the edge length of $S$ plus the edge length of $T$ ?

**(A)** 336 **(B)** 337 **(C)** 338 **(D)** 339 **(E)** 340